關卡七、加 1

試用眼睛辨認下列圖樣(不要數)，然後從附頁選出合適的形狀牌，並完全覆蓋在圖樣上面及填寫答案。

1

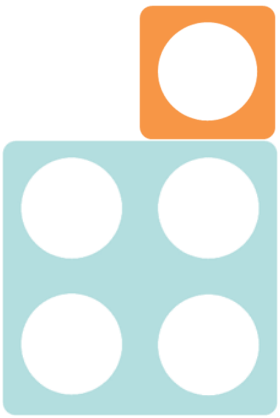

4+1 = □

2

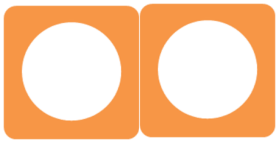

1+1 = □

3

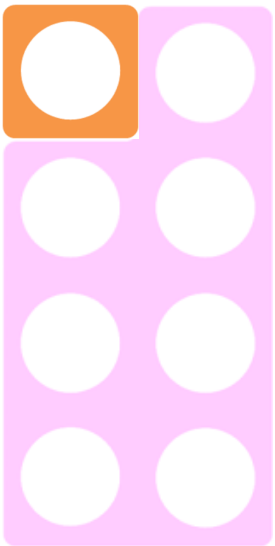

7+1 = □

4

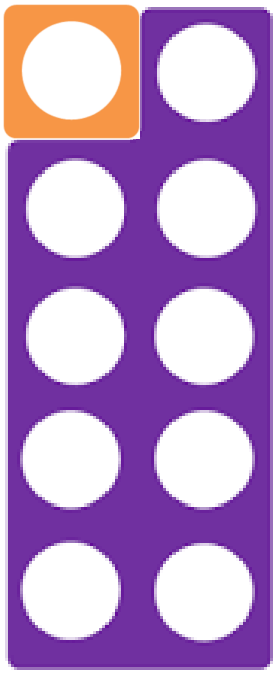

9+1 = □

請在7/6/2019或之前繳交。

附頁:

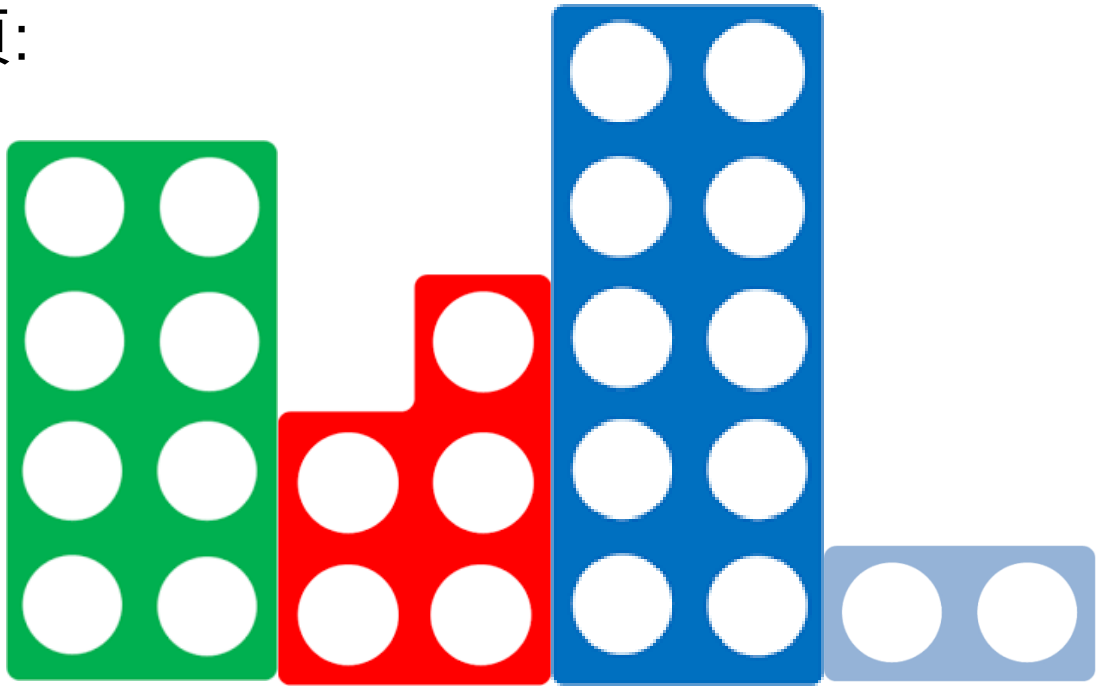

附頁:

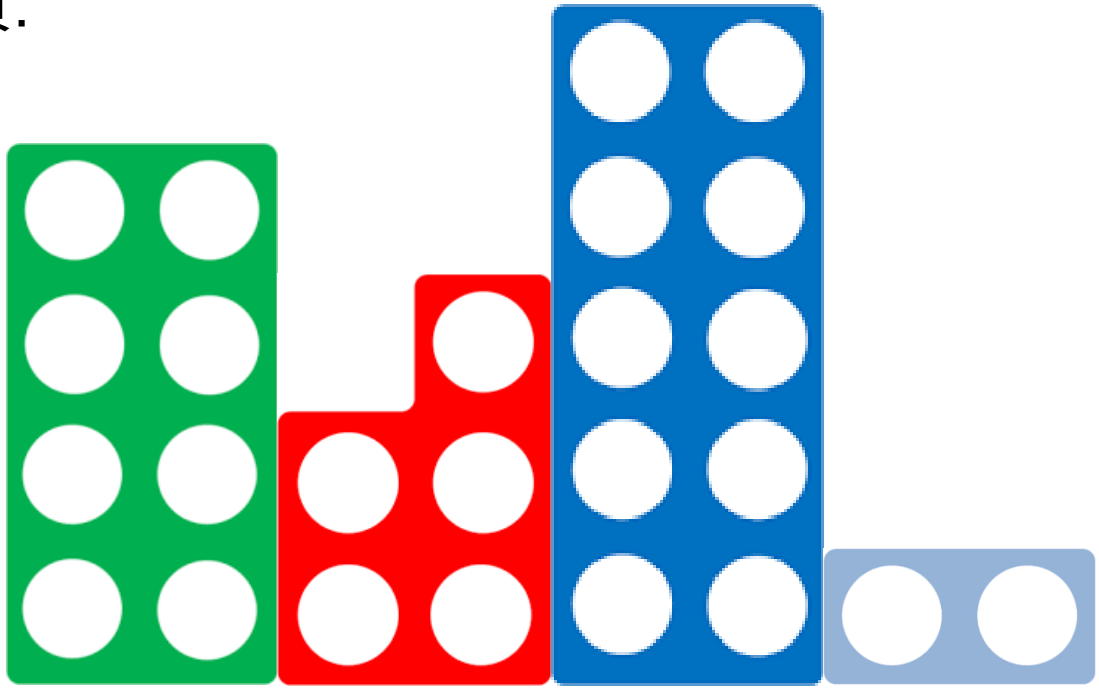